Find the missing numbers in the sequences.

a)

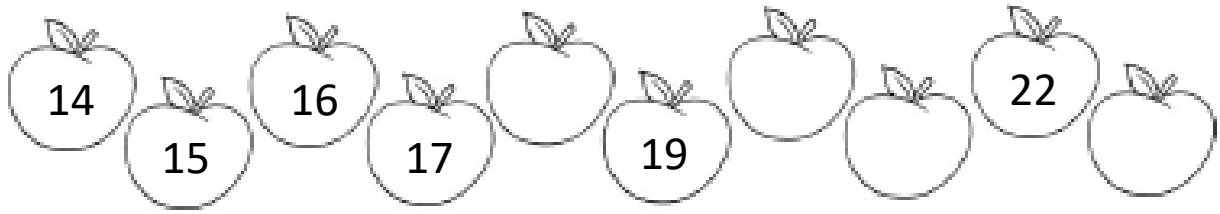

b)

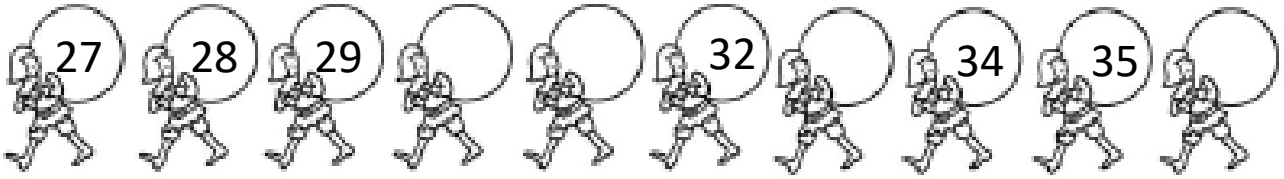

c)

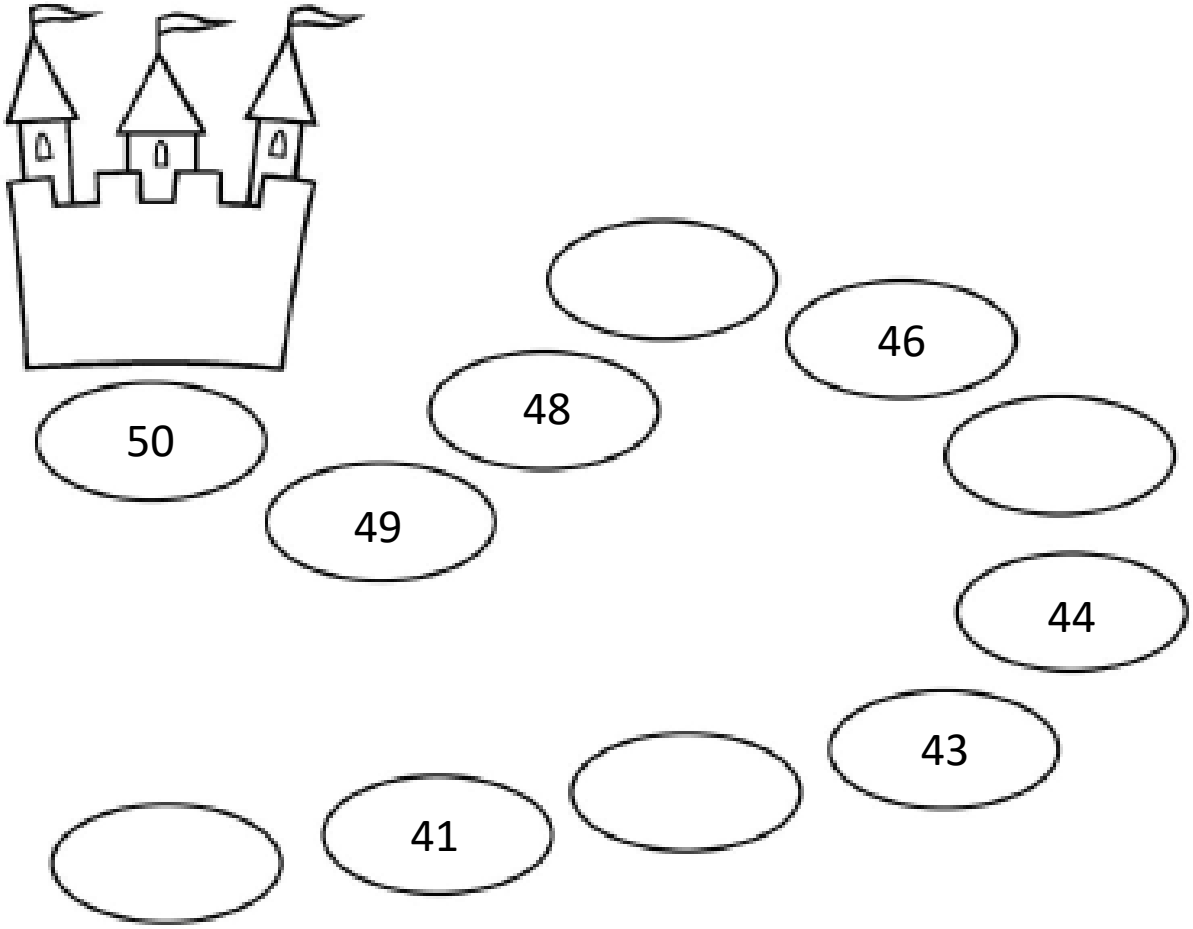

13	14	15		17		19			22

32	33	34	35			38	39		

26		28	29	30		32	33	34	

39	40	41			44		46		48

	20	21	22		24	25		27	

18		16		14	
31			28	27	
15				11	
28					
37					32
50					